Nom i cognom: _____ Data: _____

Matemàtiques

FITXA 3

SUPERFÍCIES PLANES

1/ Compta els quadres per saber la superfície de cada figura.

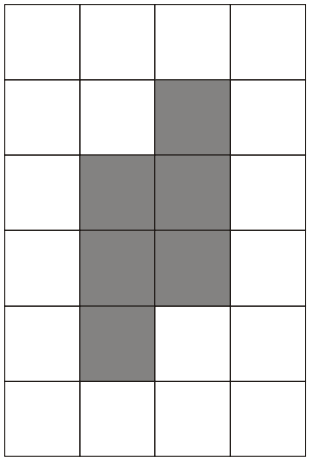

___ quadrats

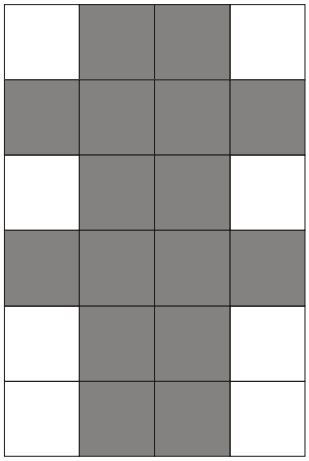

___ quadrats

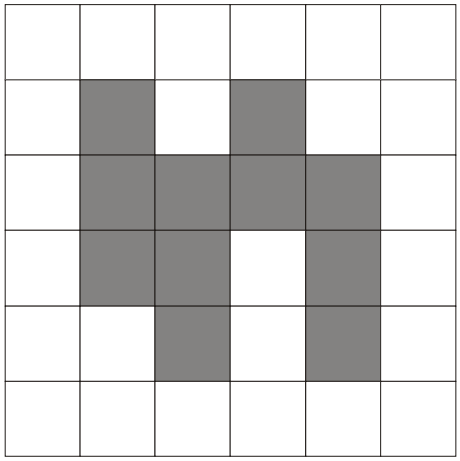

___ quadrats

2/ Dibuixa figures que tinguin la superfície indicada.

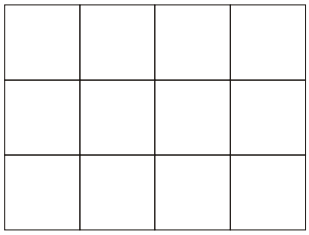

3 quadrats

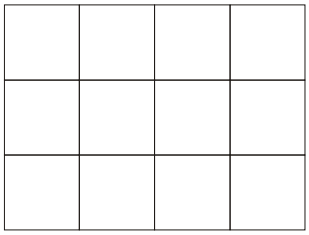

5 quadrats

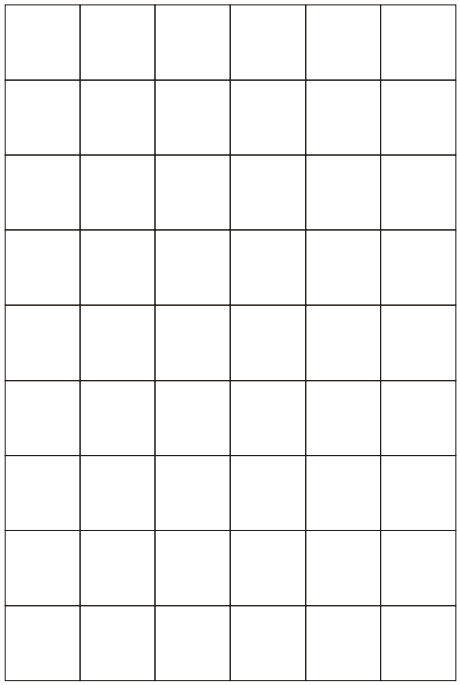

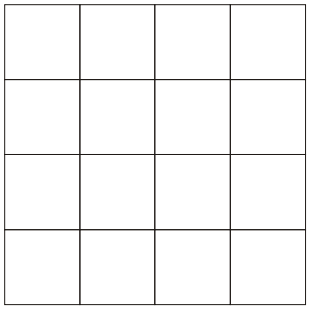

8 quadrats

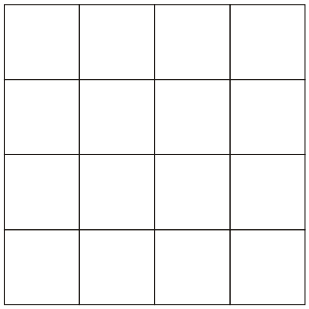

10 quadrats

24 quadrats