Perimeter and Area 2

1. Use your ruler to measure each shape and calculate perimeter and area:

a.

b.

c.

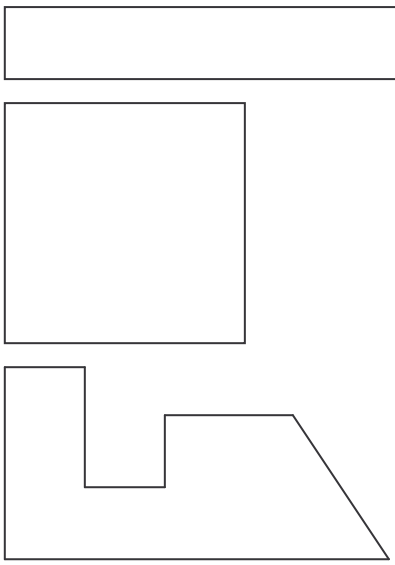

	Perimeter	area
a		
b		
c		

2. Calculate perimeter and area of all these shapes:

a.

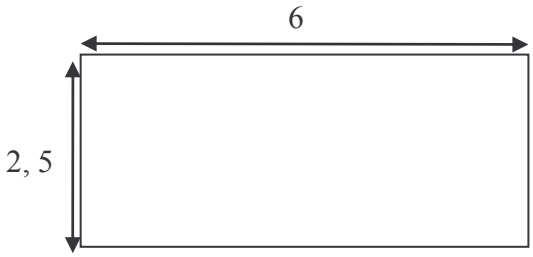

b.

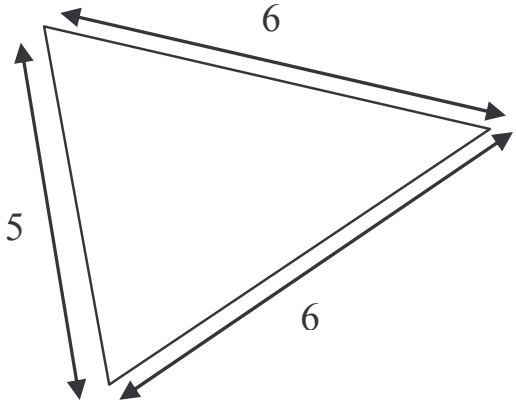

c.

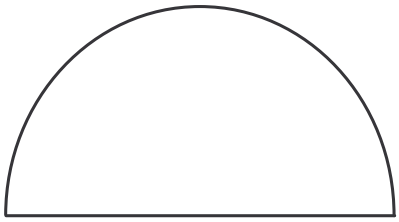

d = 5.2cm

	Perimeter	area
a		
b		
c		