Nom: ..... Data: .....

Operacions amb cucs

FITXA 3

Completa les restes fent servir el cuc de dalt.

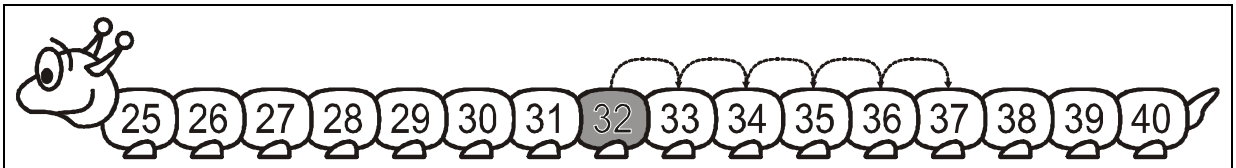

32 + 5 = ...

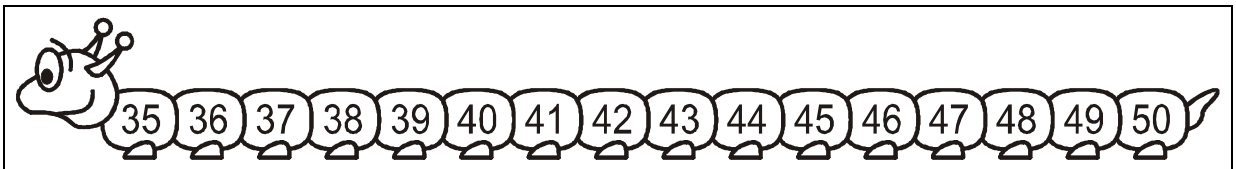

38 + 7 = ...

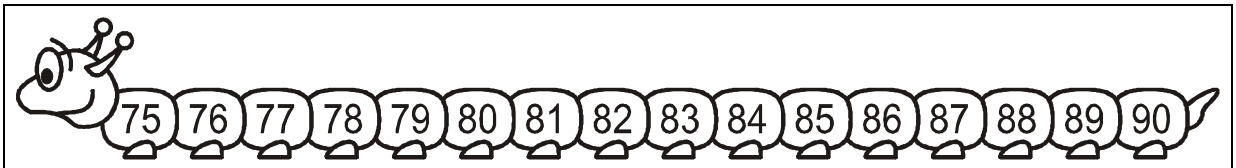

81 + 5 = ...

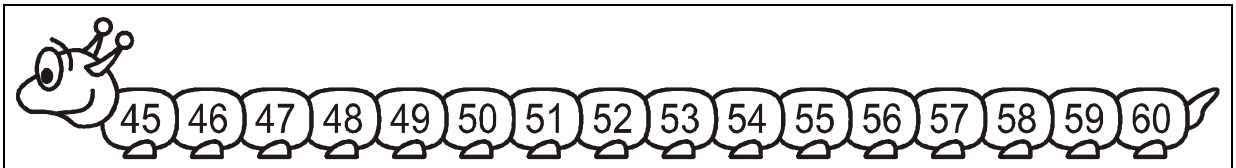

50 + 2 = ...

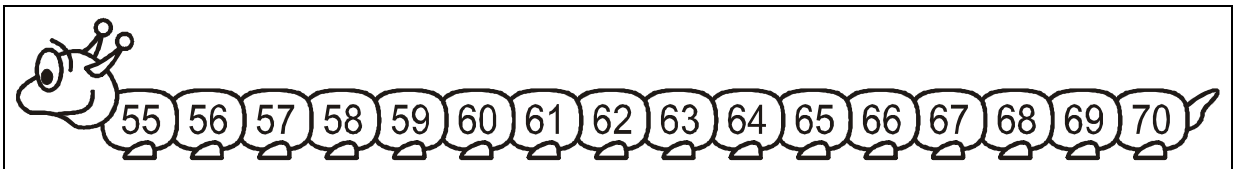

59 + 6 = ...