Nom: ..... Data: .....

Operacions amb cucs

FITXA 5

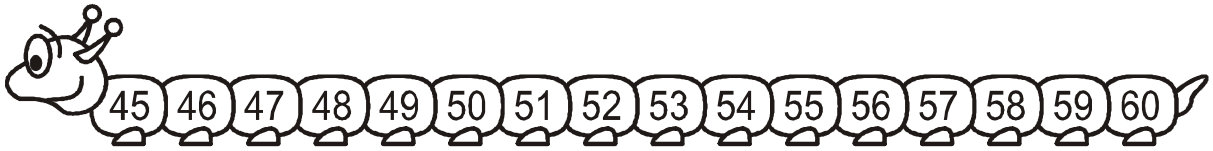

Completa les restes fent servir el cuc de dalt.

51 - 4 = ...

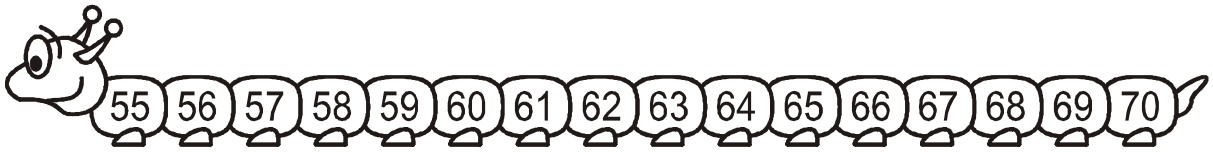

65 - 7 = ...

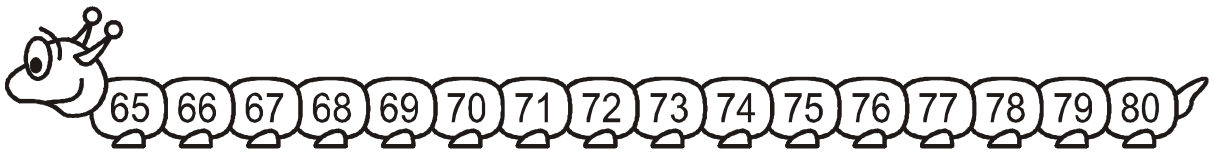

69 + 8 = ...

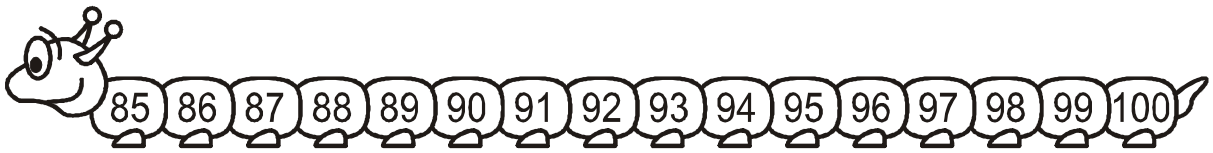

88 - 2 = ...

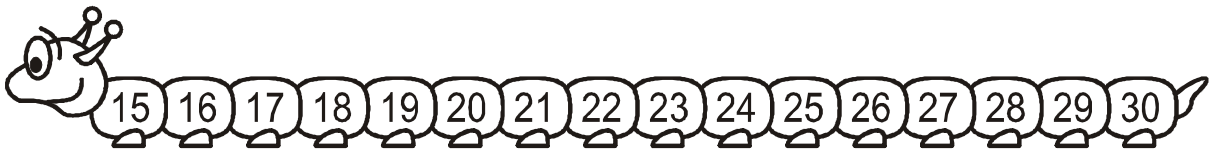

15 + 6 = ...