
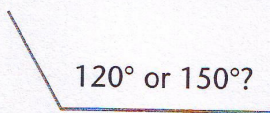


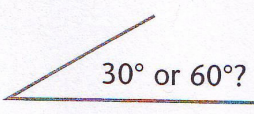


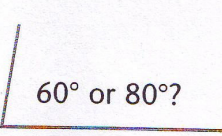






NAME.....DATE.....

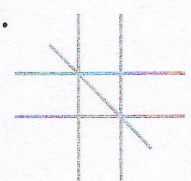
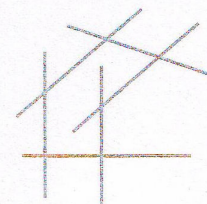
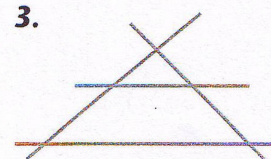


UNIT 1 ASSESSMENT

PART 1

a) Identify these angles as acute or obtuse:	b) Estimate these angles:	c) Measure these angles:
1. 	1. 	1. 
2. 	2. 	2. 
3. 	3. 	3. 
4. 	4. 	4. 

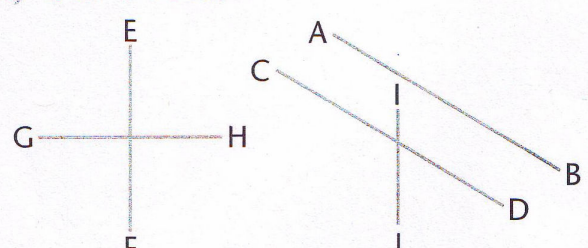
PART 2

a) How many pairs of parallel lines can you see in these diagrams?

1. 	2. 	3. 	4. 	5. 
--	--	---	--	--

b) How many pairs of perpendicular lines can you see in the diagrams above?

c) True or false?

	<ol style="list-style-type: none">GH and IJ are parallelEF and IJ are parallelEF and GH are perpendicularPerpendicular lines always cross each otherAB and CD are parallel
---	--