NAME……..DATE……Worksheet 4.11

FIND THE AREA

1 Find the area, in squares, of each rectangle.

(a)

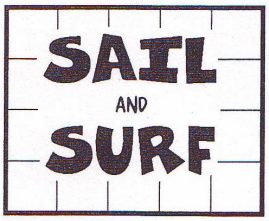

Area = _____ squares

(b)

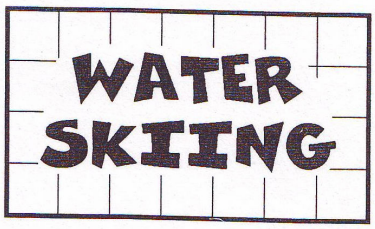

Area = _____

2 Find each area, in squares.

(a)

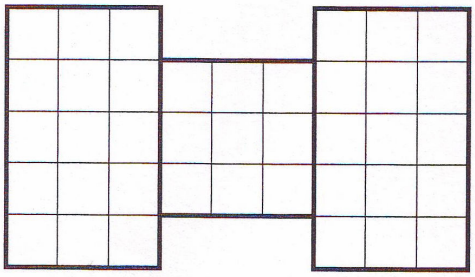

Area = _____

(b)

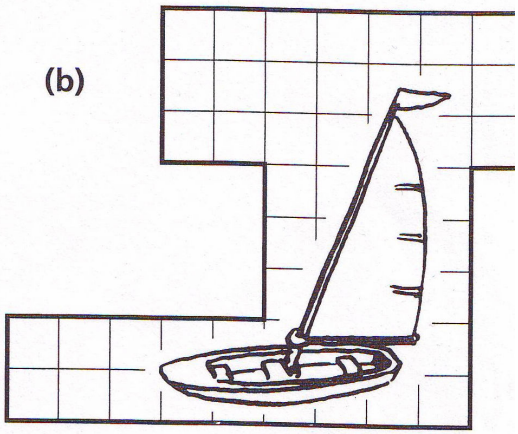

Area = _____

(c)

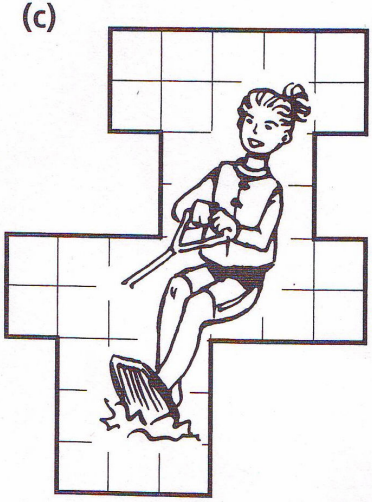

Area = _____

(d)

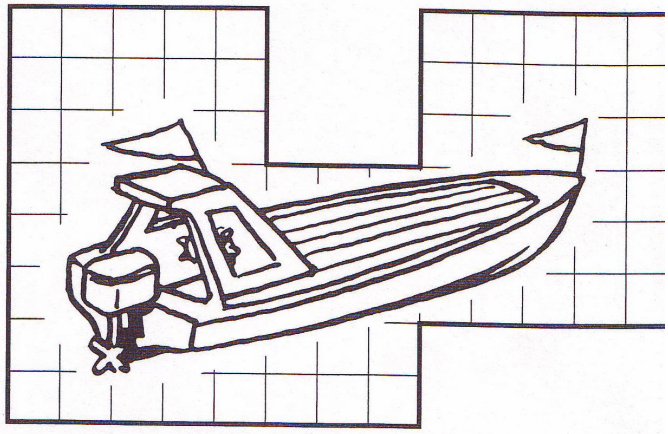

Area = _____